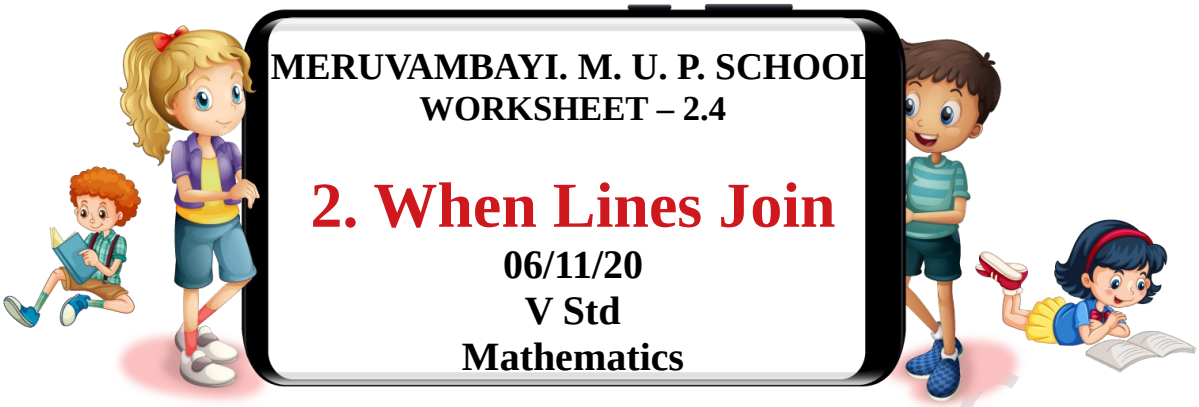

MERUVAMBAYI. M. U. P. SCHOOL
WORKSHEET – 2.4

2. When Lines Join

06/11/20
V Std
Mathematics

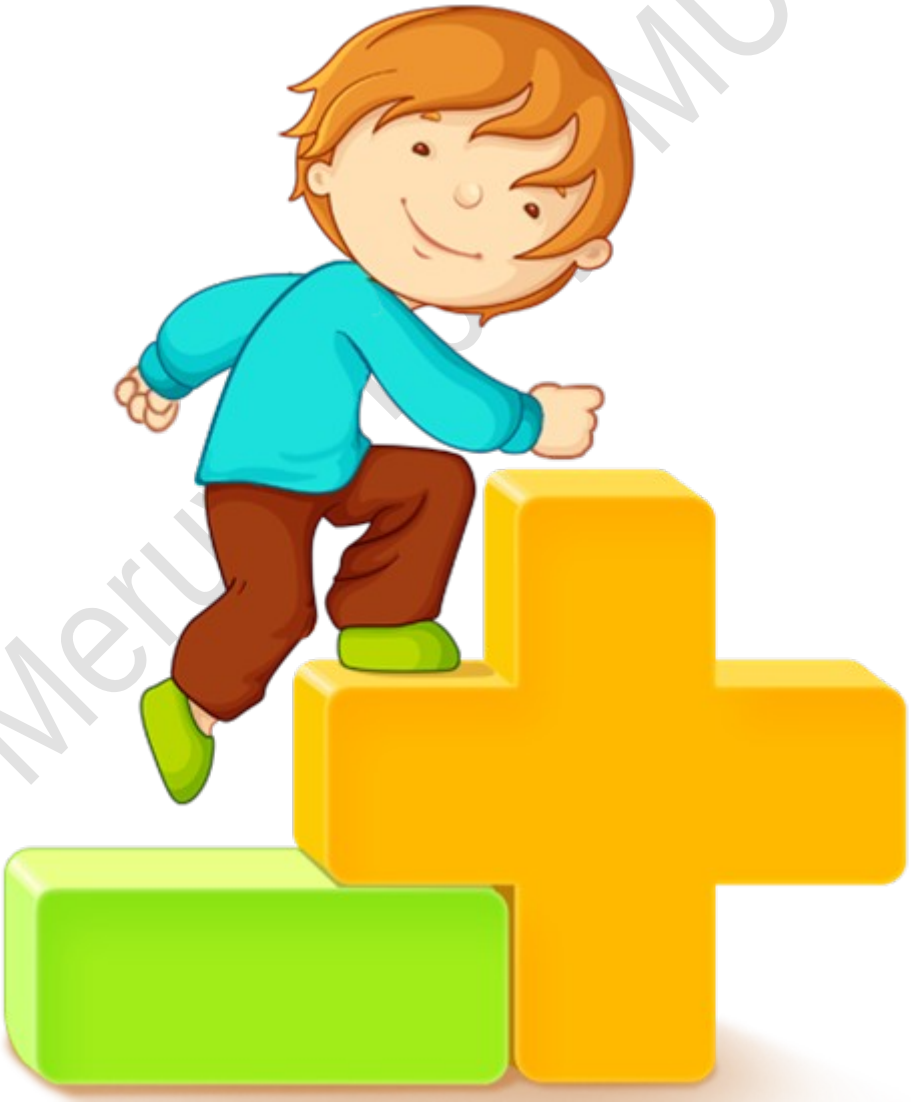

Meru MUPS

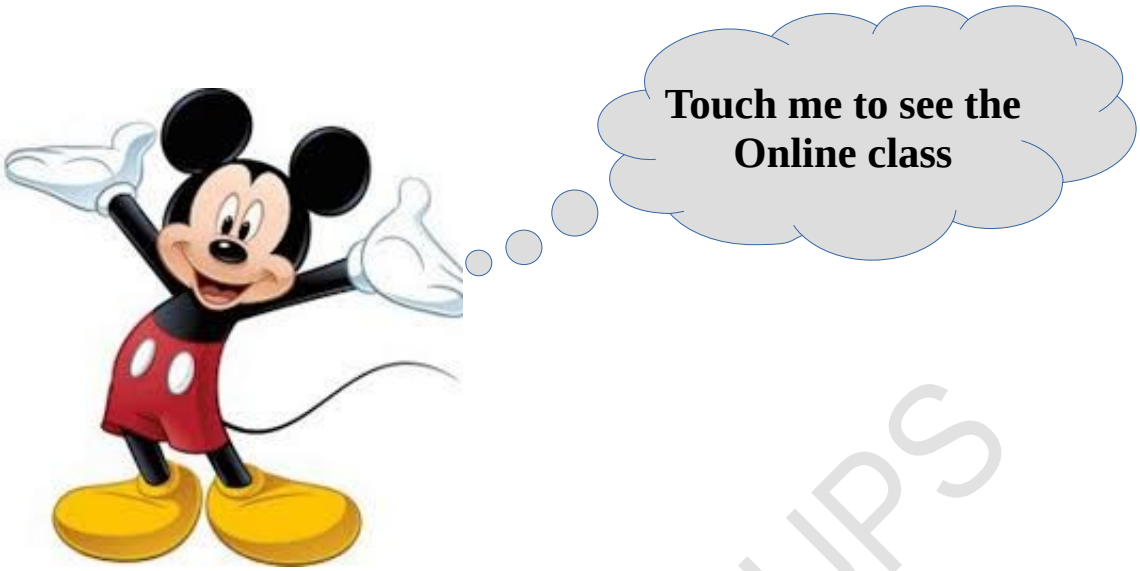

ACTIVITY 1

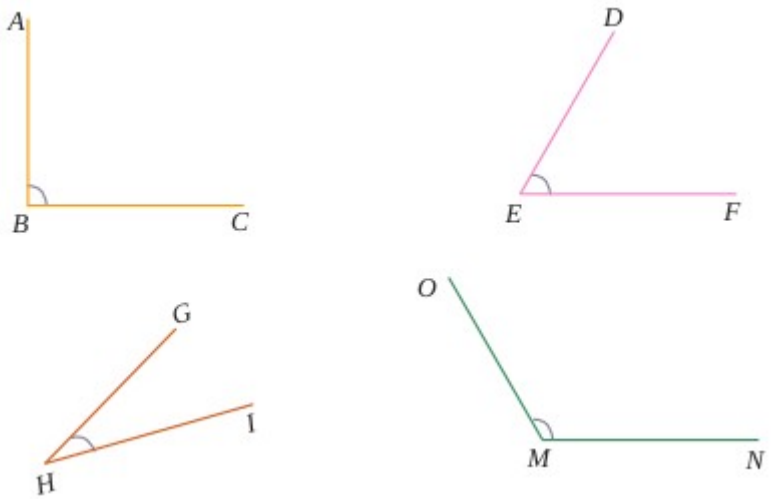

Some angles are shown below:

Navambaji MUPS

a. Which is the smallest among these?

.....

b. And the largest?

.....

c. Write the names of all these in order of their sizes.

.....

ACTIVITY 2

a.

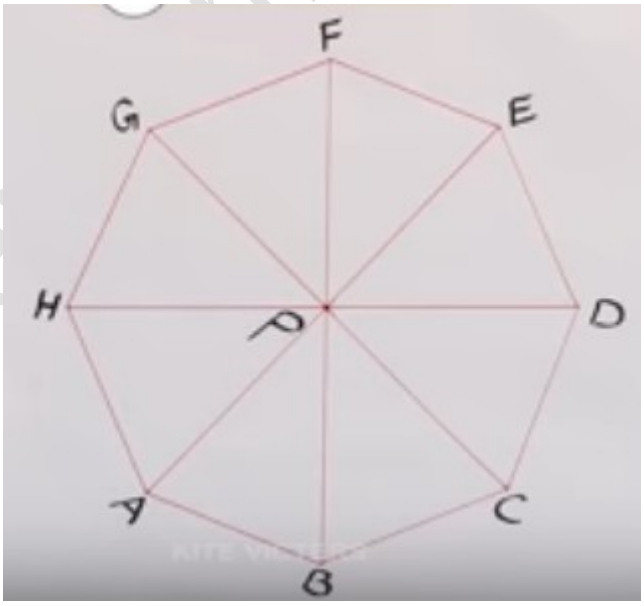

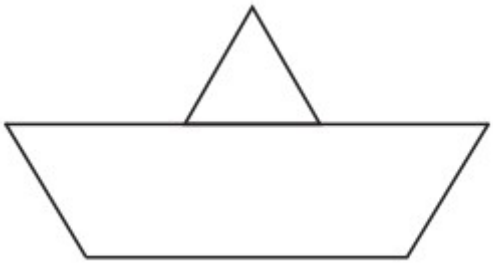

Mehambay MUPS

Construct an octagon as shown above. Name the sides.

Write at least five angles.

.....

b. How many angles are there in this picture?

.....

Name the sides and write all the angles in the given picture.

.....

ACTIVITY 3

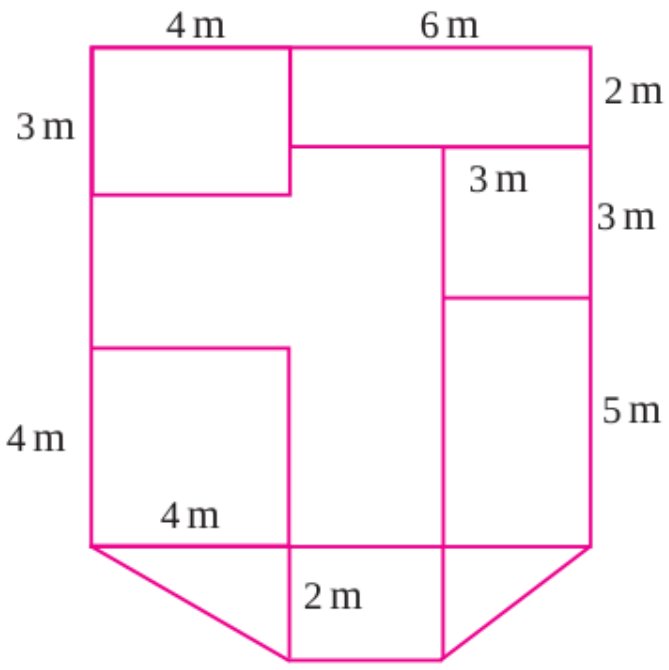

The floor plan of a house is as shown below.

Meri Shayi MUPS

2 metres in the actual floor is taken as
1 centimetre in this plan.
Can you draw it in your notebook, taking
1 centimetre for 1 metre?

Watch the online class and note down all the important points given there
Do all the activities and send to the teacher.

All The Best

Moruvambayi PS