2

When Lines Join

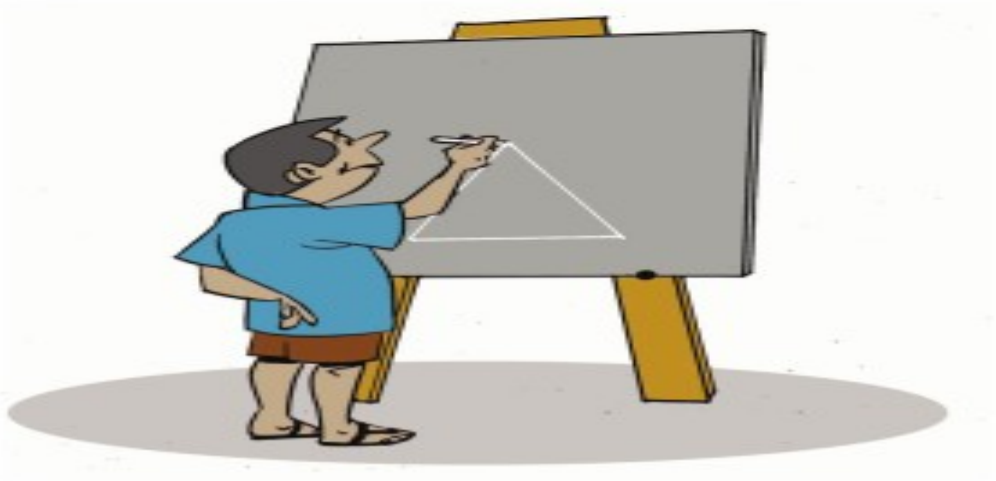

STRAIGHT AND SLANTED

Observe the following pictures

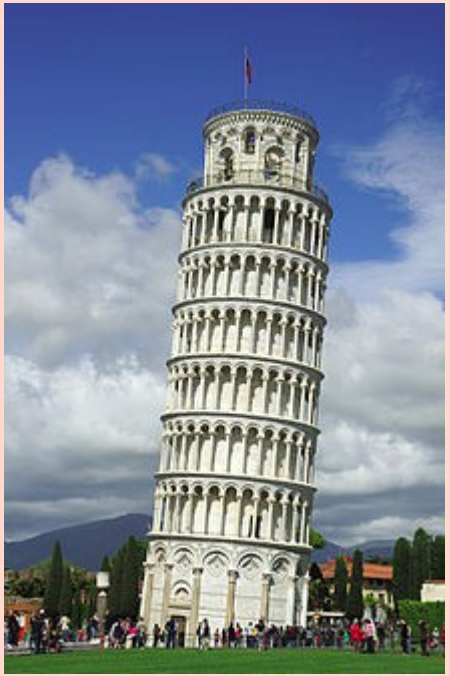

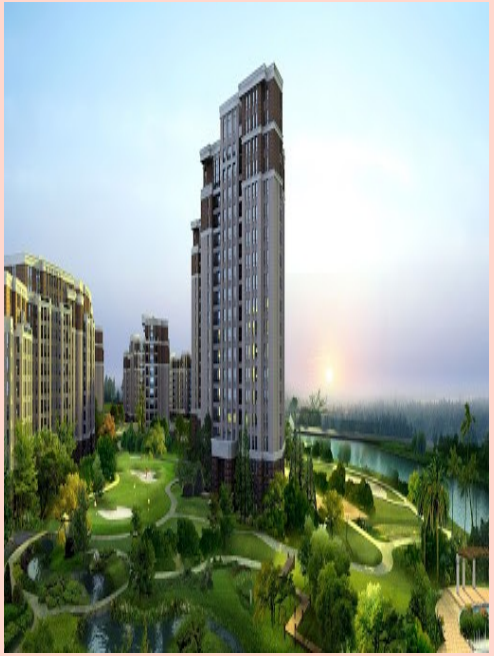

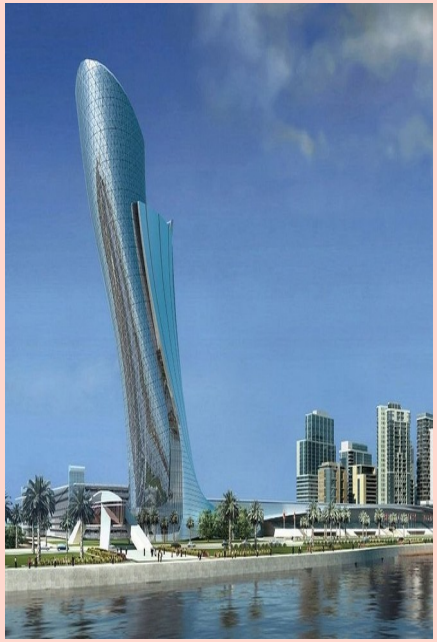

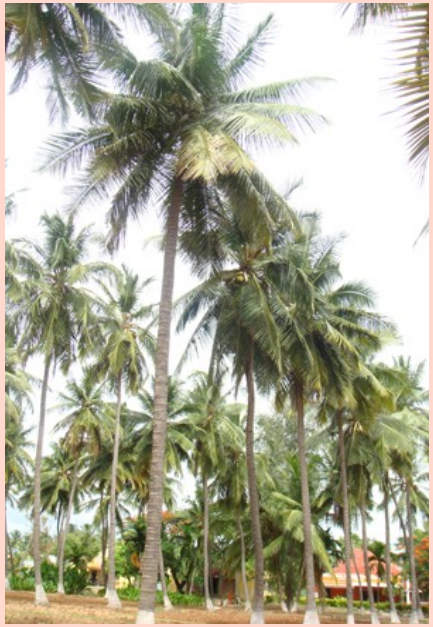

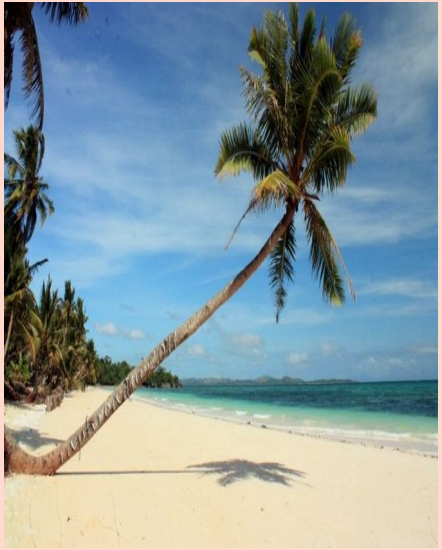

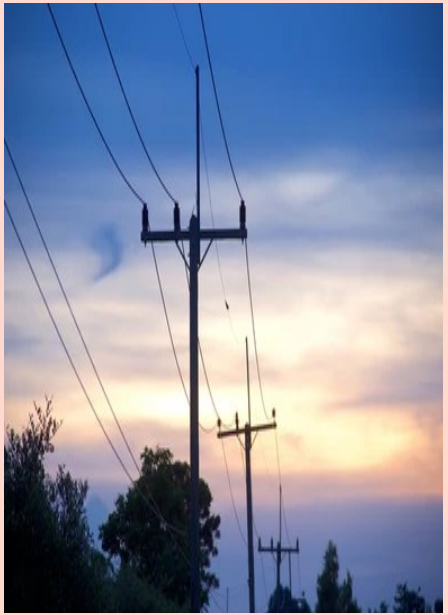

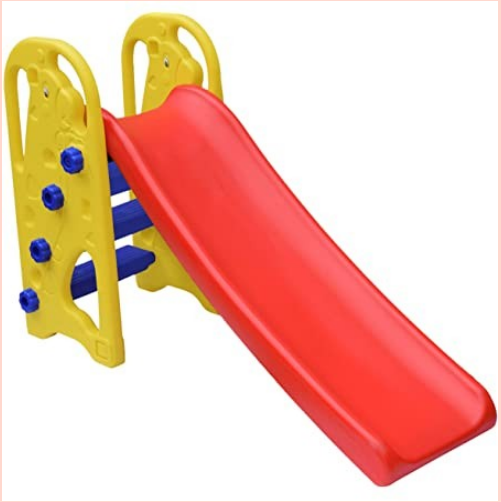

What are the peculiarities of these pictures ?

Some are going upward means straight up and some are slanted

Classify these pictures as straight up and slanted

QUADRILATERALS (FOUR SIDES)

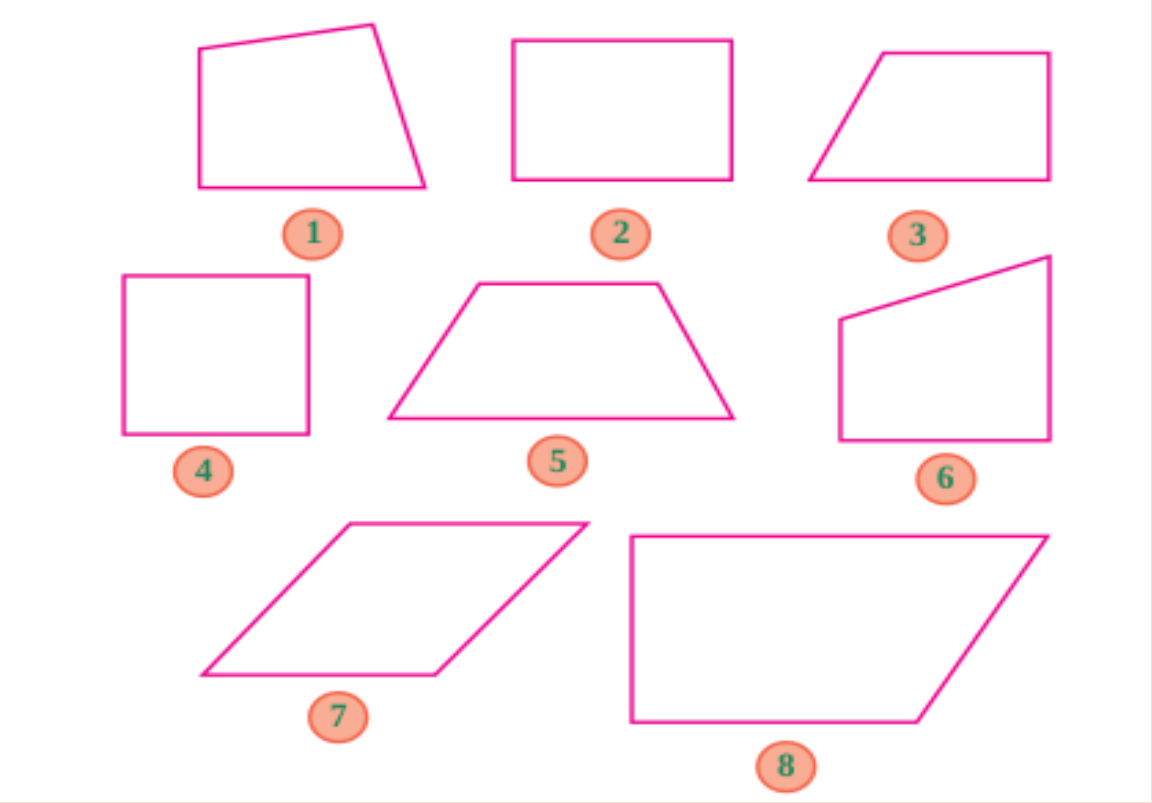

In these quadrilaterals, some sides go straight up from the bottom line and some are at a slant

Look at the figures and complete the table

Figure	Upright	Slanted
1	Left line	Right line
2		
3		
4		
5		Left line, right line
6		
7		
8		

POLYGONS

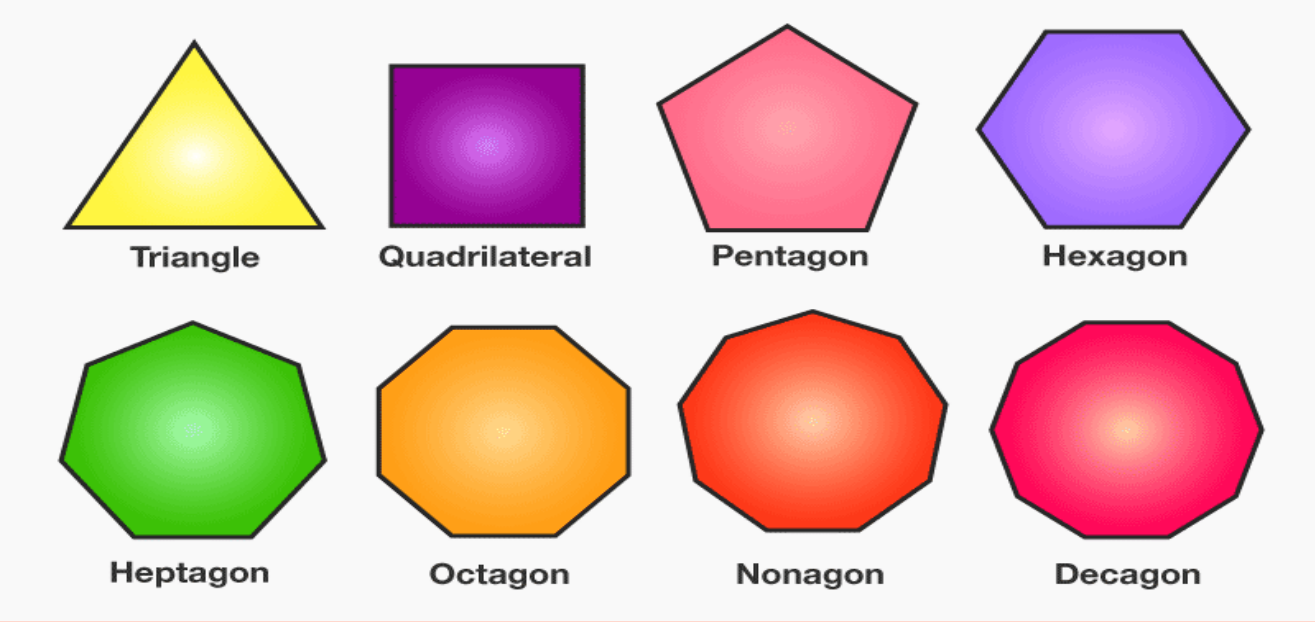

Geometrical figures made up of lines are named according to the number of sides